Identify 2D Shapes and 3D Objects **Answers**

Using the word bank, write the correct name of each 2D shape and 3D object below.

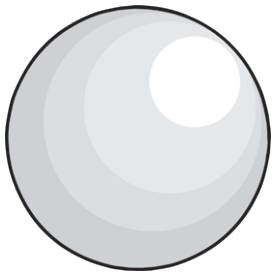	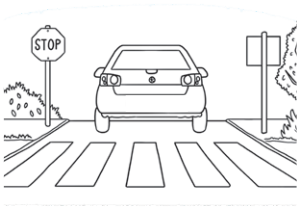	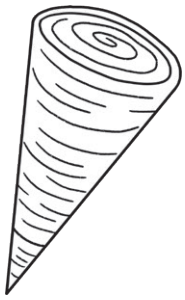	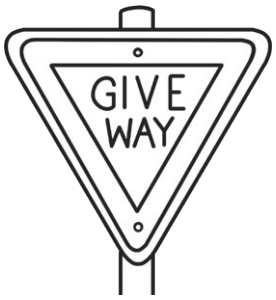
sphere	**rectangle**	**cone**	**triangle**
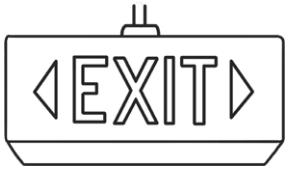	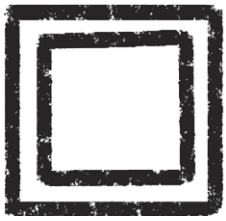	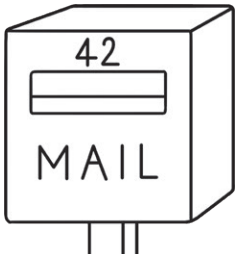	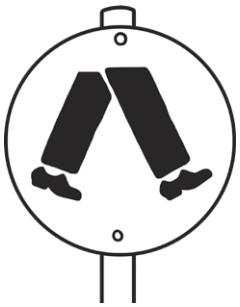
rectangular prism	**square**	**cube**	**circle**